Name : _____ Score : _____

Area - Compound Shapes

Find the area of shaded region. Round the answer to 2 decimal places if necessary.

1)

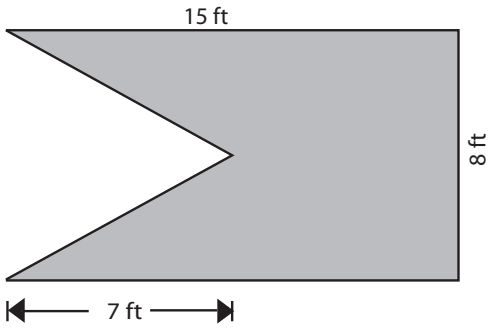

Area = _____

2)

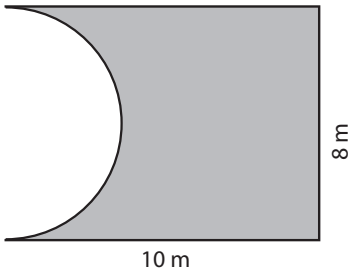

Area = _____

3)

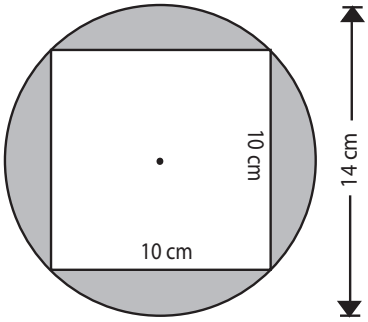

Area = _____

4)

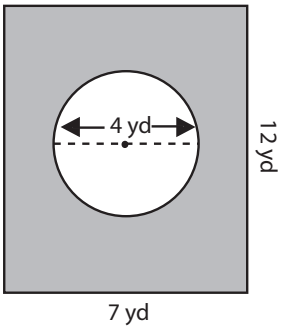

Area = _____

5)

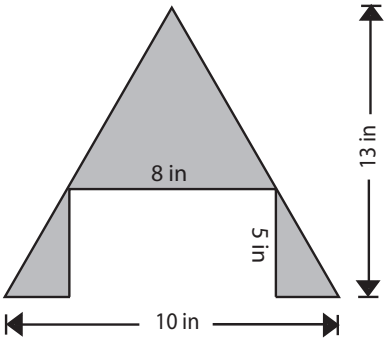

Area = _____

6)

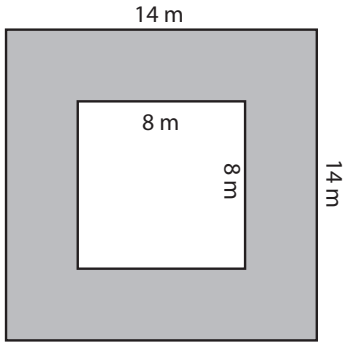

Area = _____